Numicon Shape Number Bonds of 10 Missing Numbers

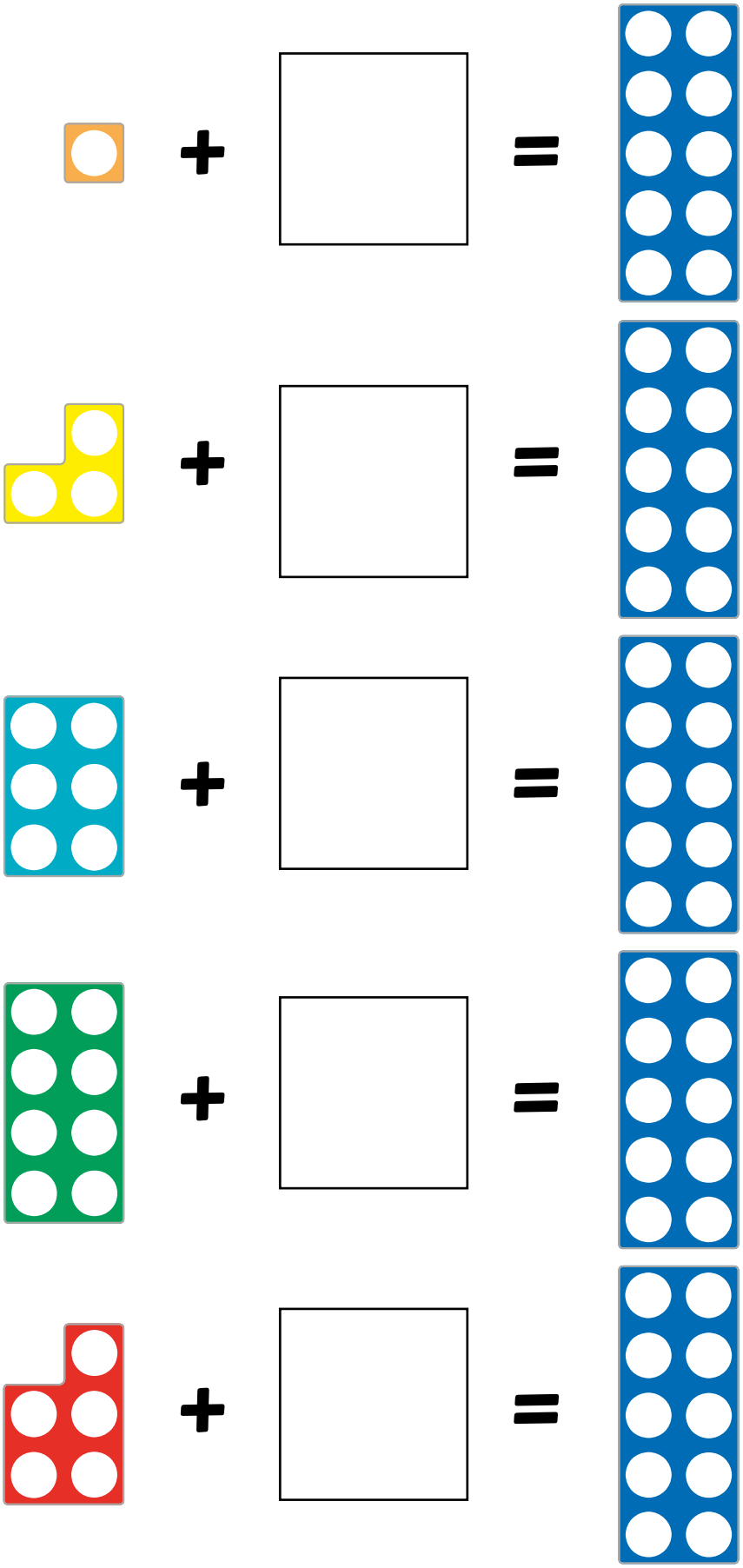

Use the Numicon Shapes to work out the missing number in each question.

visit twinkl.com
visit oxfordprimary.co.uk/numicon-apparatus

Click Here for Support with using Interactive PDFs

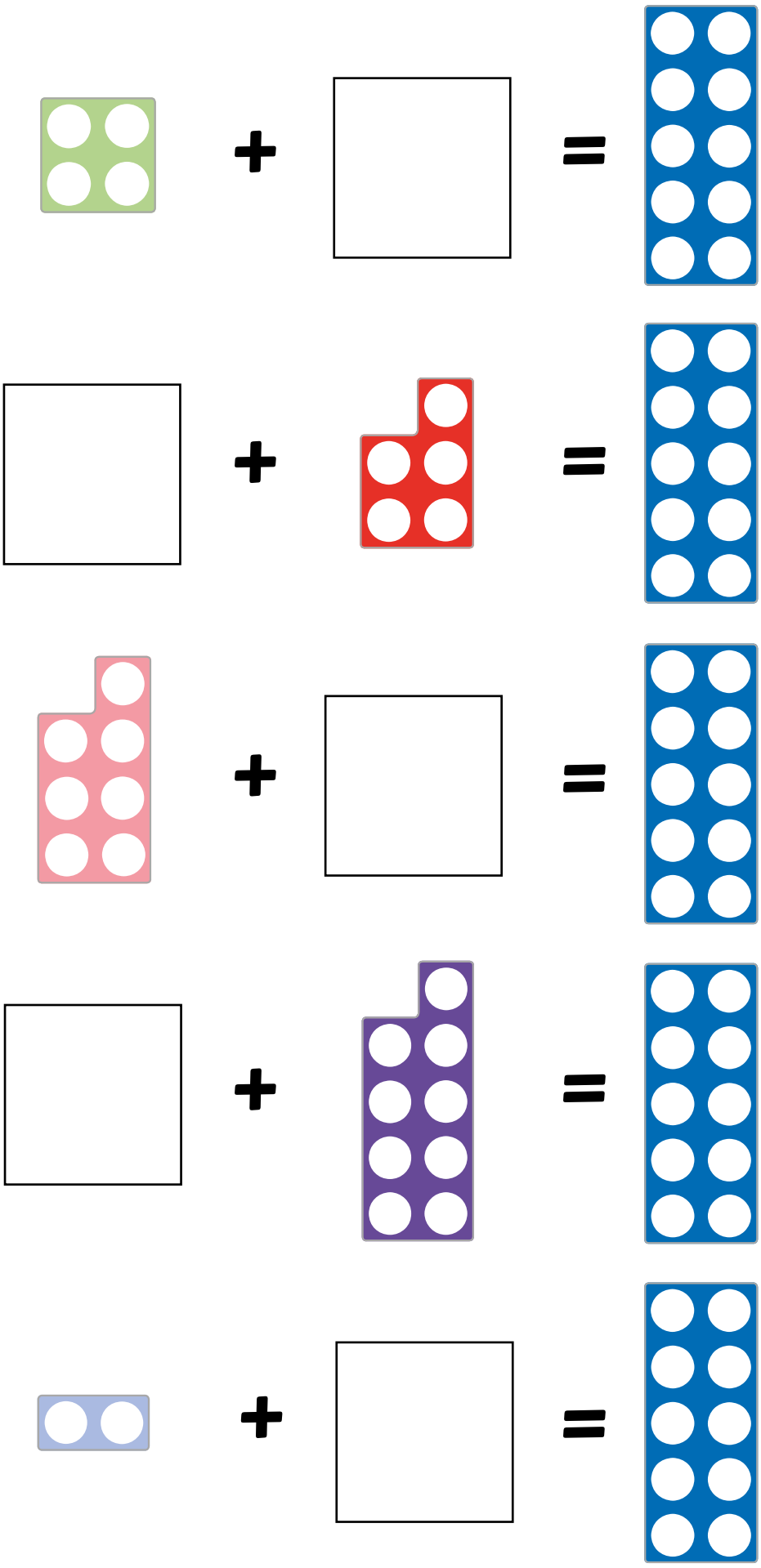

visit twinkl.com
visit oxfordprimary.co.uk/numicon-apparatus
Click Here for Support with using Interactive PDFs