Numicon Shape Number Bonds of 10 Missing Numbers

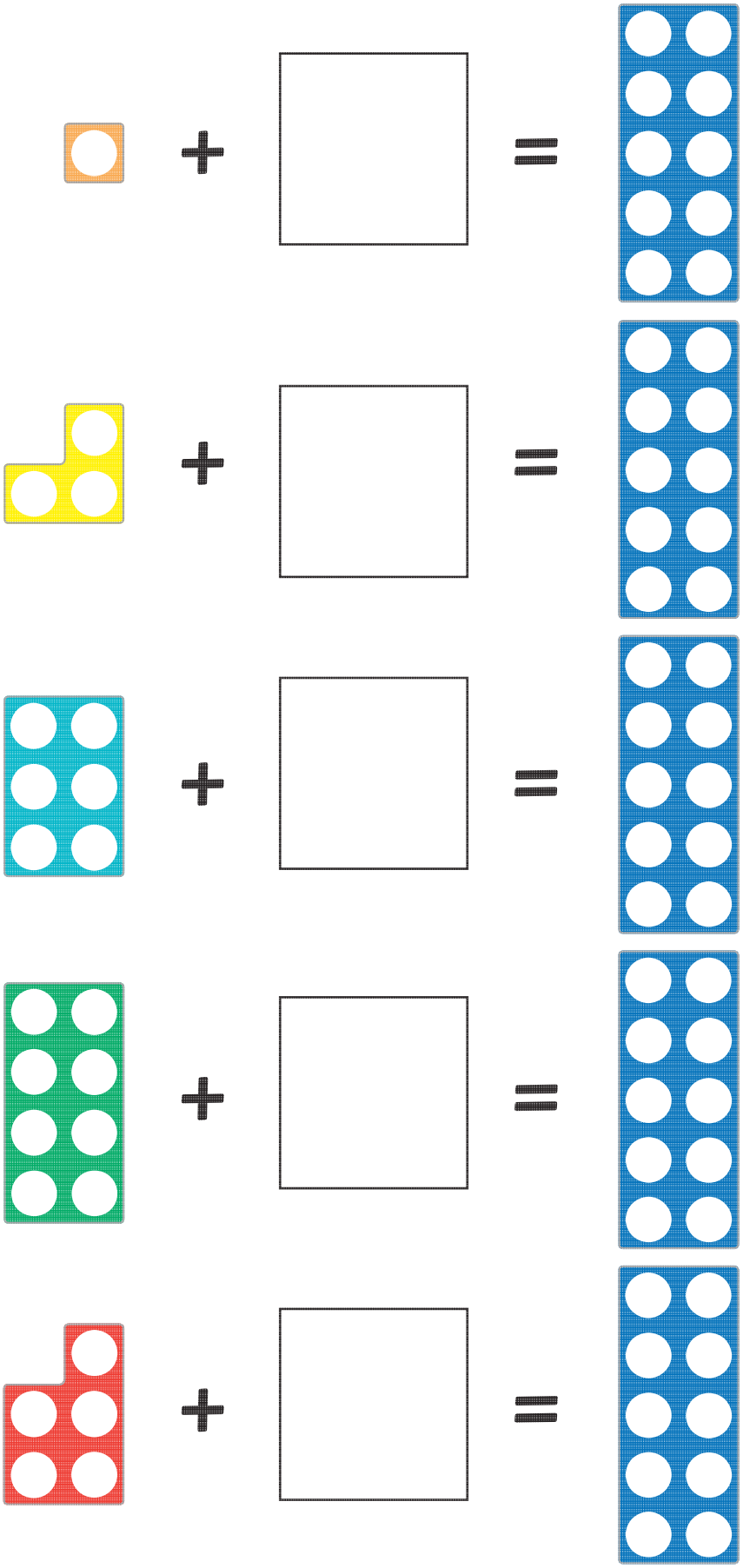

Use the Numicon Shapes to work out the missing number in each question.

visit twinkl.com
visit oxfordprimary.co.uk/numicon-apparatus

Numicon is a registered trade mark © Oxford University Press.

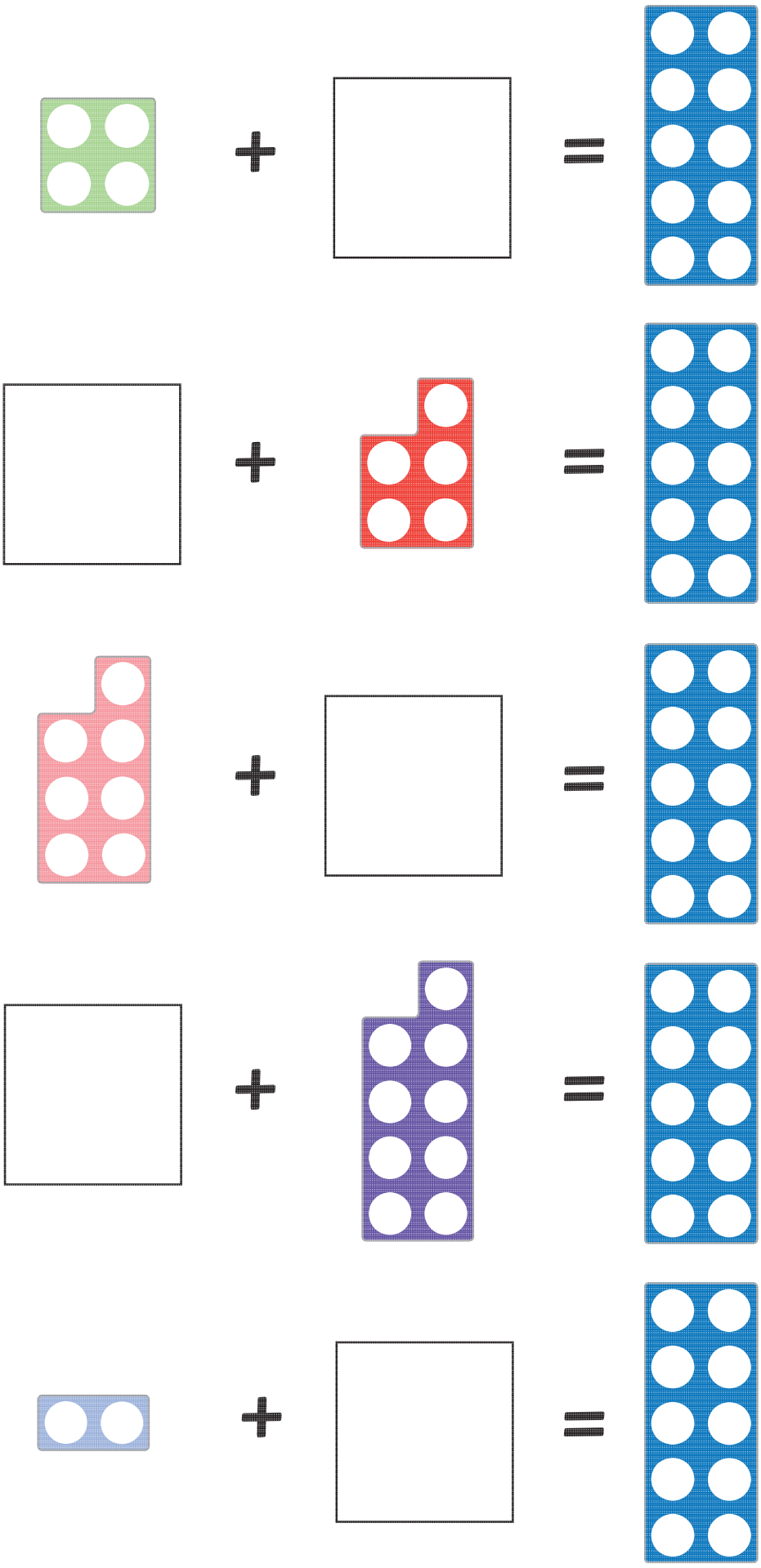

visit twinkl.com
visit oxfordprimary.co.uk/numicon-apparatus

Numicon is a registered trade mark © Oxford University Press.